NUMBER GAME

TRY TO FIGURE OUT THE NUMBER EACH PICTURE REPRESENTS

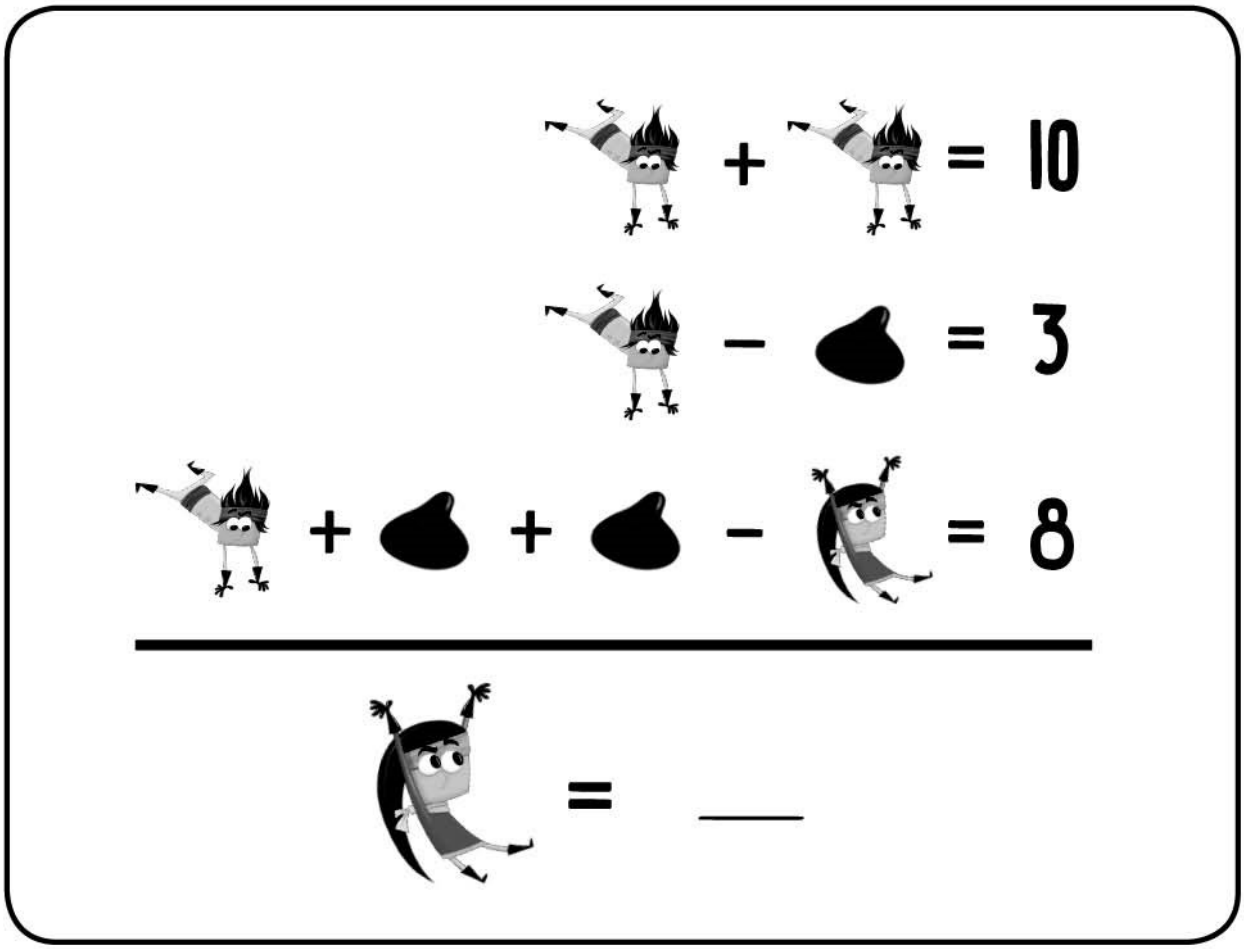

...FOR SOME HELP ALONG THE WAY

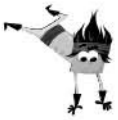 = ___ 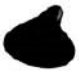 = ___

NUMBER GAME ANSWER: 1